3 Écris la somme contenue dans chaque portemonnaie.

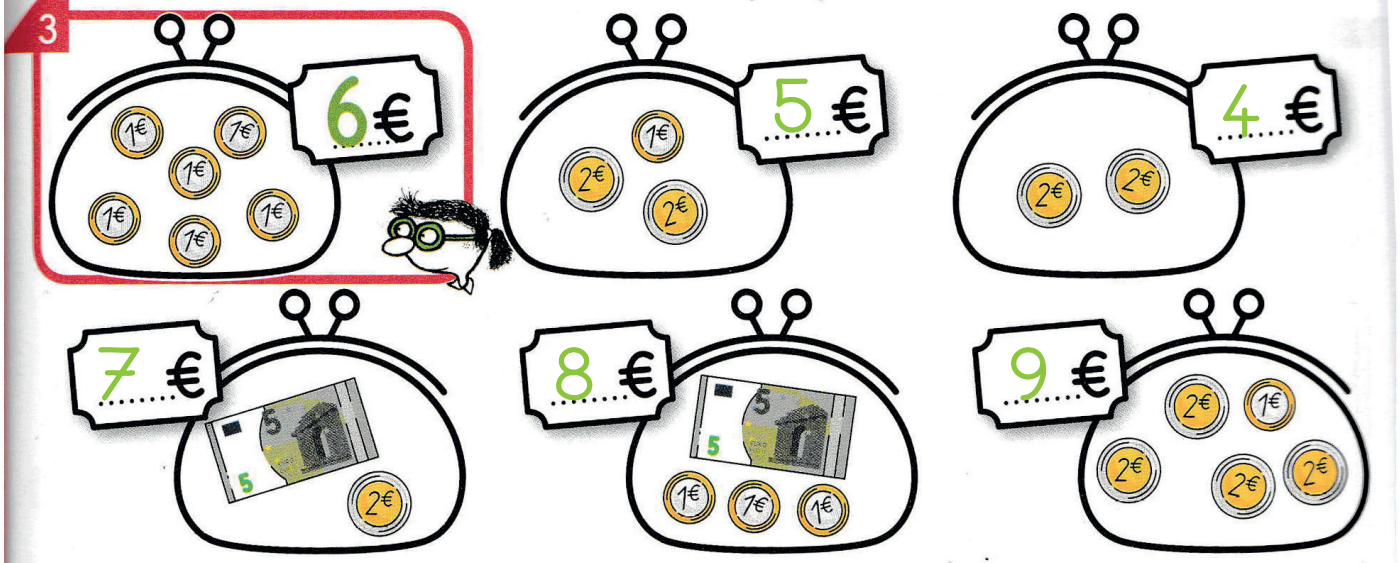

4 Barre ce qui est en trop pour payer exactement les objets à acheter.

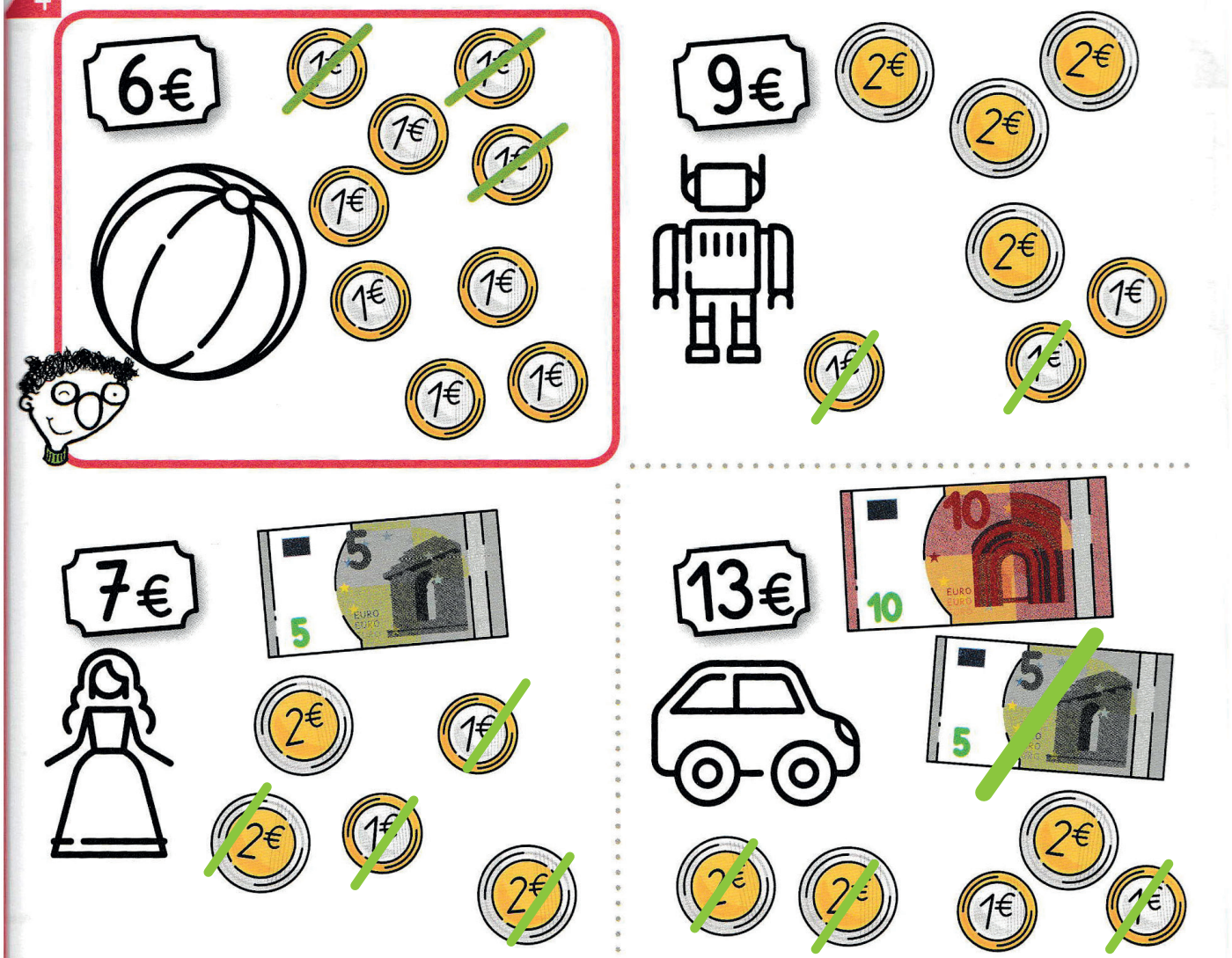

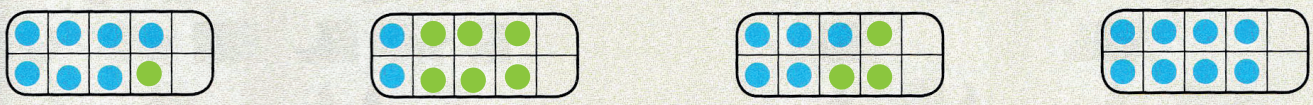

7 + ...1... = 8 2 + ...6... = 8 5 + ...3... = 8 8 + ...0... = 8